# EEE2035F EXAM
# SIGNALS AND SYSTEMS I

University of Cape Town
Department of Electrical Engineering

June 2016
2 hours

---

**Information**

- The exam is closed-book.
- There are *8* questions totaling 75 marks. You must answer all of them.
- Marks are awarded based on method and clarity of presentation. Just writing down the answer is not a good strategy.
- The last page of this exam paper contains an information sheet with standard Fourier transforms, transform properties, and some trigonometric identities.
- You have 2 hours.

---

1.

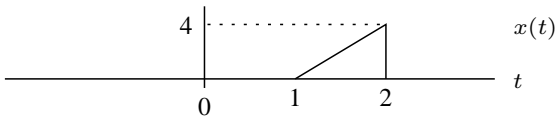

Consider the signal below:

Plot the following:

(a) $y_1(t) = x(1-t)$

(b) $y_2(t) = x(t+1/2)\delta(t-1)$

(c) $y_3(t) = x(t/2-1)$

(d) $y_4(t) = \int_{-\infty}^{t} x(\lambda)d\lambda$

(e) $y_5(t) = \frac{d}{dt}x(t)$.

(10 marks)

---

2. Note that the systems in the three parts of this question are different.

(a) The input $x(t)$ and the output $y(t)$ of a system $T_a$ are related by the equation

$$y(t) = x(t-1) + x(1-t).$$

Is the system time invariant?

(b)

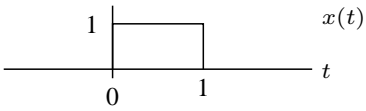

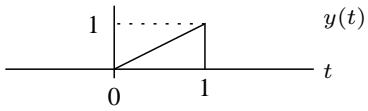

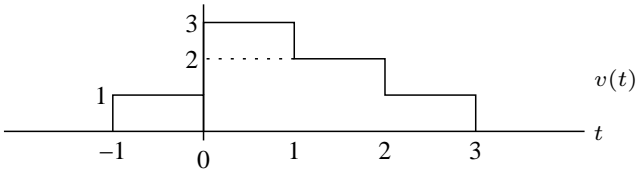

When the input to a LTI system $T_b$ is $x(t)$ below then the output is $y(t)$:

Find the output when the input is the following:

(c) A LTI system $T_c$ with input $x(t)$ and output $y(t)$ is governed by the input-output relationship

$$y(t) = \frac{1}{3}(x(t+1) + x(t) + x(t-1)).$$

Plot the impulse response of the system.

(10 marks)

---

3. A system with impulse response

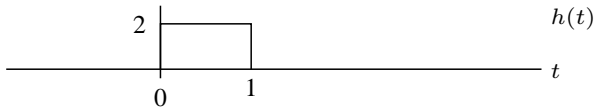


is driven by an input signal

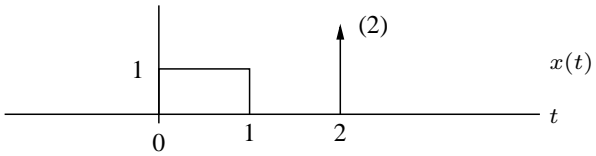


Find and plot the output $y(t)$.

(10 marks)

4.

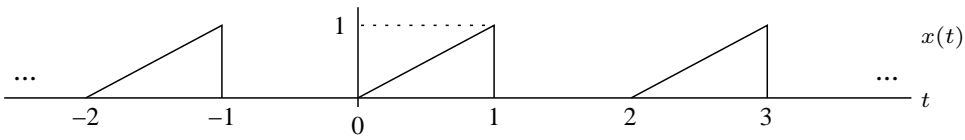

The signal

can be written in the form

$$x(t) = \sum_{k=-\infty}^{\infty} c_k e^{jk\pi t},$$

where the coefficients satisfy

$$c_k = \begin{cases} 1/4 & (k = 0) \\ \frac{1}{jk\pi}\left[\frac{1}{k\pi}\sin(k\pi/2)e^{-jk\pi/2} - \frac{1}{2}e^{-jk\pi}\right] & (\text{otherwise}). \end{cases}$$

(a) Show that $|c_2| = \frac{1}{4\pi}$ and $\angle c_2 = \frac{\pi}{2}$. What frequency is associated with this coefficient?

(b) What is the value of the coefficient $c_{-2}$?

(c)

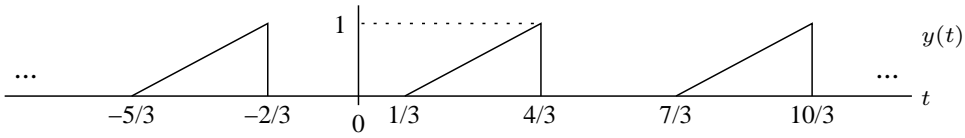

The signal

can be written in the form $y(t) = \sum_{k=-\infty}^{\infty} d_k e^{jk\pi t}$. Show that $d_k = c_k e^{-jk\pi/3}$.

(d) What are the values $|d_2|$ and $\angle d_2$?

(10 marks)

5. A LTI system generates the output

$$y(t) = (e^{-2t} - e^{-3t})u(t)$$

in response to the input $x(t) = e^{-2t}u(t)$.

(a) Show that the frequency response of the system is

$$H(\omega) = \frac{1}{j\omega + 3}.$$

(b) Determine the unit impulse response $h(t)$ of the system.

(c) Sketch the magnitude response $|H(\omega)|$ and phase response $\angle H(\omega)$ of the system.

(d) What is the output $y(t)$ of the system when the input is $x(t) = e^{j3t}$?

(10 marks)

---

6. A system with input $x(t)$ and output $y(t)$ is described by the differential equation

$$\frac{d^2}{dt^2}y(t) - 5\frac{d}{dt}y(t) + 6y(t) = -\frac{d}{dt}x(t).$$

(a) Show that the frequency response of the system is

$$H(\omega) = \frac{-j\omega}{(j\omega - 3)(j\omega - 2)}.$$

(b) Find the impulse response of the system. You can use the partial fraction expansion below if necessary:

$$\frac{-1}{(s-2)(s-3)} = \frac{1}{(s-2)} - \frac{1}{(s-3)}.$$

(10 marks)

---

7. The Fourier transform of signal $x(t)$ is given by

$$X(\omega) = \frac{2}{(j\omega)}(1 - \cos(\omega)).$$

(a) Without calculating $x(t)$ find the Fourier transform $Y(\omega)$ of $y(t) = x(0.5t - 2)$.

(b) Show that the following is a valid Fourier pair:

$$\frac{1}{2}(\delta(t-1) + \delta(t+1)) \quad \overset{\mathcal{F}}{\longleftrightarrow} \quad \cos(\omega).$$

(c) Find the inverse Fourier transform $x(t)$. You may use the result from (b) if required.

(10 marks)

---

8.

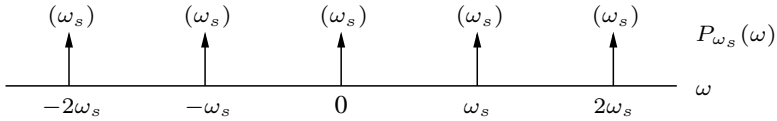

The periodic impulse train signal

$$P_{\omega_s}(\omega) = \omega_s \sum_{k=-\infty}^{\infty} \delta(\omega - k\omega_s)$$

is sketched below:

(a)

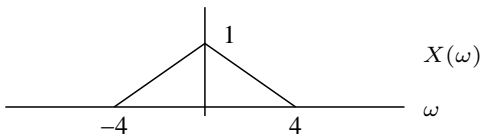

Suppose the signal $x(t)$ has the following spectrum:

Sketch $Y(\omega) = P_{\omega_s}(\omega) * X(\omega)$ for $\omega_s = 10$.

(b) What is the smallest value of $\omega_s$ for which the signal $x(t)$ can be recovered from $Y(\omega) = P_{\omega_s}(\omega) * X(\omega)$?

(c) Specify a filter $H(\omega)$ that can be used to reconstruct $x(t)$ from $Y(\omega)$ in part (a).

(5 marks)

---

# INFORMATION SHEET

## Fourier transform properties

| Property | Transform Pair/Property |
|---|---|
| Linearity | $ax(t) + bv(t) \leftrightarrow aX(\omega) + bV(\omega)$ |
| Time shift | $x(t-c) \leftrightarrow X(\omega)e^{-j\omega c}$ |
| Time scaling | $x(at) \leftrightarrow \frac{1}{a}X(\frac{\omega}{a}) \quad a > 0$ |
| Time reversal | $x(-t) \leftrightarrow X(-\omega) = \overline{X(\omega)}$ |
| Multiplication by power of $t$ | $t^n x(t) \leftrightarrow j^n \frac{d^n}{d\omega^n} X(\omega) \quad n = 1, 2, \ldots$ |
| Frequency shift | $x(t)e^{j\omega_0 t} \leftrightarrow X(\omega - \omega_0) \quad \omega_0$ real |
| Multiplication by $\cos(\omega_0 t)$ | $x(t)\cos(\omega_0 t) \leftrightarrow \frac{1}{2}[X(\omega+\omega_0) + X(\omega-\omega_0)]$ |
| Differentiation in time domain | $\frac{d^n}{dt^n}x(t) \leftrightarrow (j\omega)^n X(\omega) \quad n = 1, 2, \ldots$ |
| Integration | $\int_{-\infty}^{t} x(\lambda)d\lambda \leftrightarrow \frac{1}{j\omega}X(\omega) + \pi X(0)\delta(\omega)$ |
| Convolution in time domain | $x(t) * v(t) \leftrightarrow X(\omega)V(\omega)$ |
| Multiplication in time domain | $x(t)v(t) \leftrightarrow \frac{1}{2\pi}X(\omega) * V(\omega)$ |
| Parseval's theorem | $\int_{-\infty}^{\infty} x(t)v(t)dt = \frac{1}{2\pi}\int_{-\infty}^{\infty} \overline{X(\omega)}V(\omega)d\omega$ |
| Parseval's theorem (special case) | $\int_{-\infty}^{\infty} x^2(t)dt = \frac{1}{2\pi}\int_{-\infty}^{\infty} \lvert X(\omega)\rvert^2 d\omega$ |
| Duality | $X(t) \leftrightarrow 2\pi x(-\omega)$ |

## Common Fourier Transform Pairs

| $x(t) = \frac{1}{2\pi}\int_{-\infty}^{\infty} X(\omega)e^{j\omega t}d\omega$ | $X(\omega) = \int_{-\infty}^{\infty} x(t)e^{-j\omega t}dt$ |
|---|---|
| $1 \quad (-\infty < t < \infty)$ | $2\pi\delta(\omega)$ |
| $-0.5 + u(t)$ | $\frac{1}{j\omega}$ |
| $u(t)$ | $\pi\delta(\omega) + \frac{1}{j\omega}$ |
| $\delta(t)$ | $1$ |
| $\delta(t-c)$ | $e^{-j\omega c} \quad (c$ any real number$)$ |
| $e^{-bt}u(t)$ | $\frac{1}{j\omega+b} \quad (b > 0)$ |
| $e^{j\omega_0 t}$ | $2\pi\delta(\omega-\omega_0) \quad (\omega_0$ any real number$)$ |
| $p_\tau(t)$ | $\tau\mathrm{sinc}\frac{\tau\omega}{2\pi}$ |
| $\tau\mathrm{sinc}\frac{\tau t}{2\pi}$ | $2\pi p_\tau(\omega)$ |
| $\left(1 - \frac{2\lvert t\rvert}{\tau}\right)p_\tau(t)$ | $\frac{\tau}{2}\mathrm{sinc}^2\left(\frac{\tau\omega}{4\pi}\right)$ |
| $\frac{\tau}{2}\mathrm{sinc}^2\frac{\tau t}{4\pi}$ | $2\pi\left(1 - \frac{2\lvert\omega\rvert}{\tau}\right)p_\tau(\omega)$ |
| $\cos(\omega_0 t + \theta)$ | $\pi[e^{-j\theta}\delta(\omega+\omega_0) + e^{j\theta}\delta(\omega-\omega_0)]$ |
| $\sin(\omega_0 t + \theta)$ | $j\pi[e^{-j\theta}\delta(\omega+\omega_0) - e^{j\theta}\delta(\omega-\omega_0)]$ |
| $\sum_{n=-\infty}^{\infty}\delta(t-nT)$ | $\frac{2\pi}{T}\sum_{k=-\infty}^{\infty}\delta(\omega - k\frac{2\pi}{T})$ |

with $p_\tau(t) = u(t+\tau/2) - u(t-\tau/2)$ and $\mathrm{sinc}(\lambda) = \sin(\pi\lambda)/(\pi\lambda)$.

## Trigonometric identities

$\sin(-\theta) = -\sin(\theta) \qquad \cos(-\theta) = \cos(\theta) \qquad \tan(-\theta) = -\tan(\theta) \qquad \sin^2(\theta) + \cos^2(\theta) = 1$

$\sin(2\theta) = 2\sin(\theta)\cos(\theta) \qquad \cos(2\theta) = \cos^2(\theta) - \sin^2(\theta) = 2\cos^2(\theta) - 1 = 1 - 2\sin^2(\theta)$

$\sin(\theta_1 + \theta_2) = \sin(\theta_1)\cos(\theta_2) + \cos(\theta_1)\sin(\theta_2) \qquad \cos(\theta_1 + \theta_2) = \cos(\theta_1)\cos(\theta_2) - \sin(\theta_1)\sin(\theta_2)$

$e^{j\theta} = \cos(\theta) + j\sin(\theta)$